Calculating perimeter

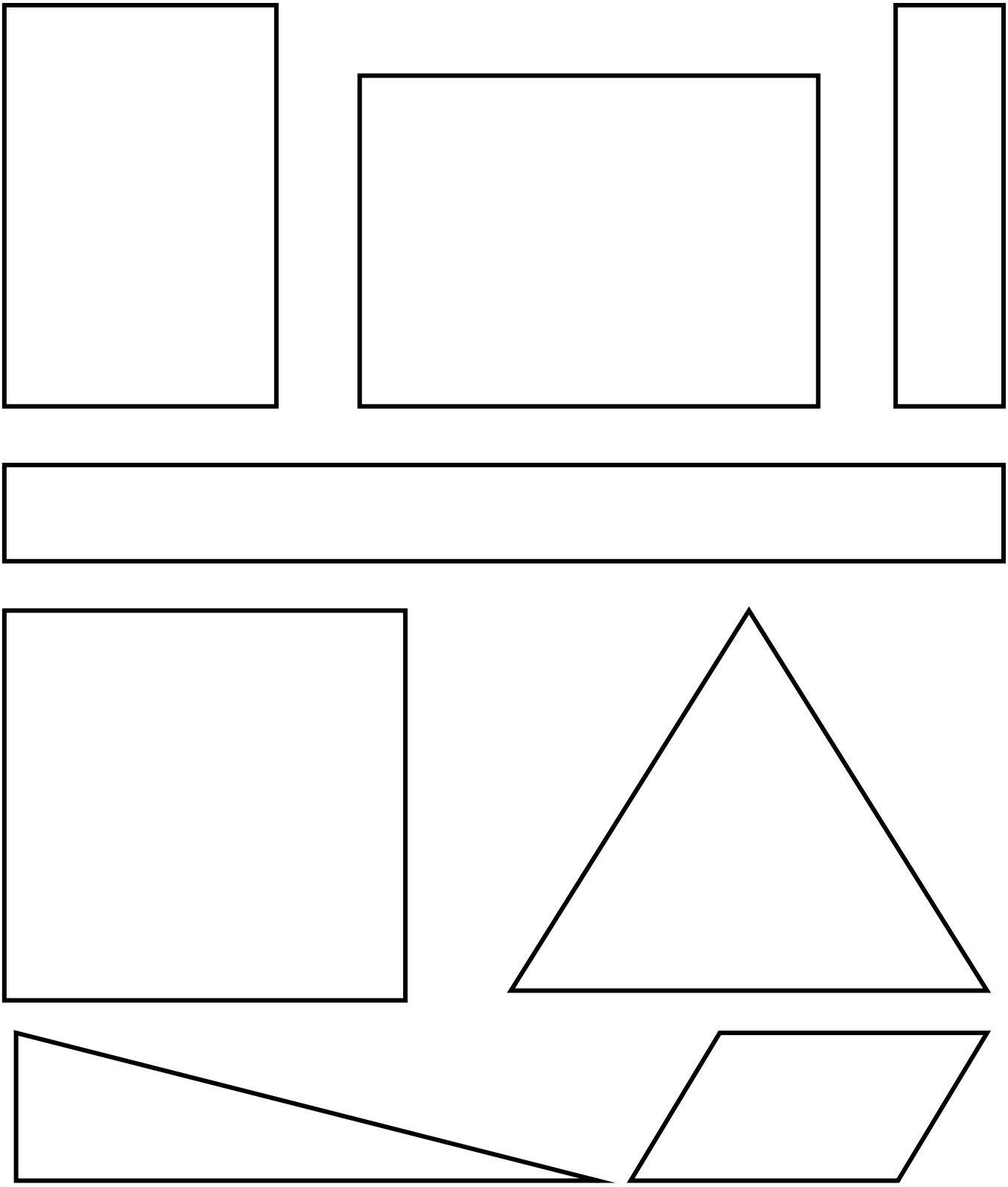

Using a ruler, measure the sides of each shape to calculate the **perimeter**. Label the length of each side in cm and mm.

Challenge

Draw as many rectangles with a **total perimeter of 24cm**. Label the length of each side in cm. Write a calculation to show the perimeter of each shape.